welk cijfer hoort erbij?
zet een rondje om het goede getal

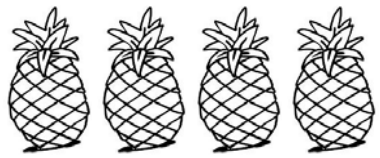	4	3	5
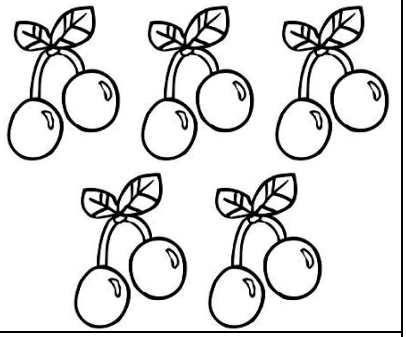	5	1	2
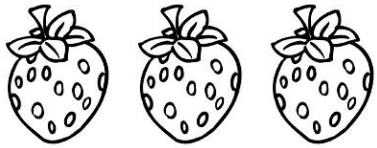	4	2	3
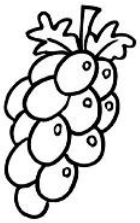	3	1	5
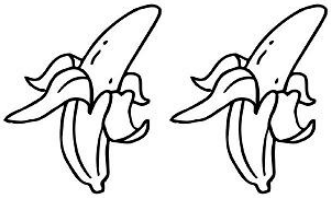	4	5	2