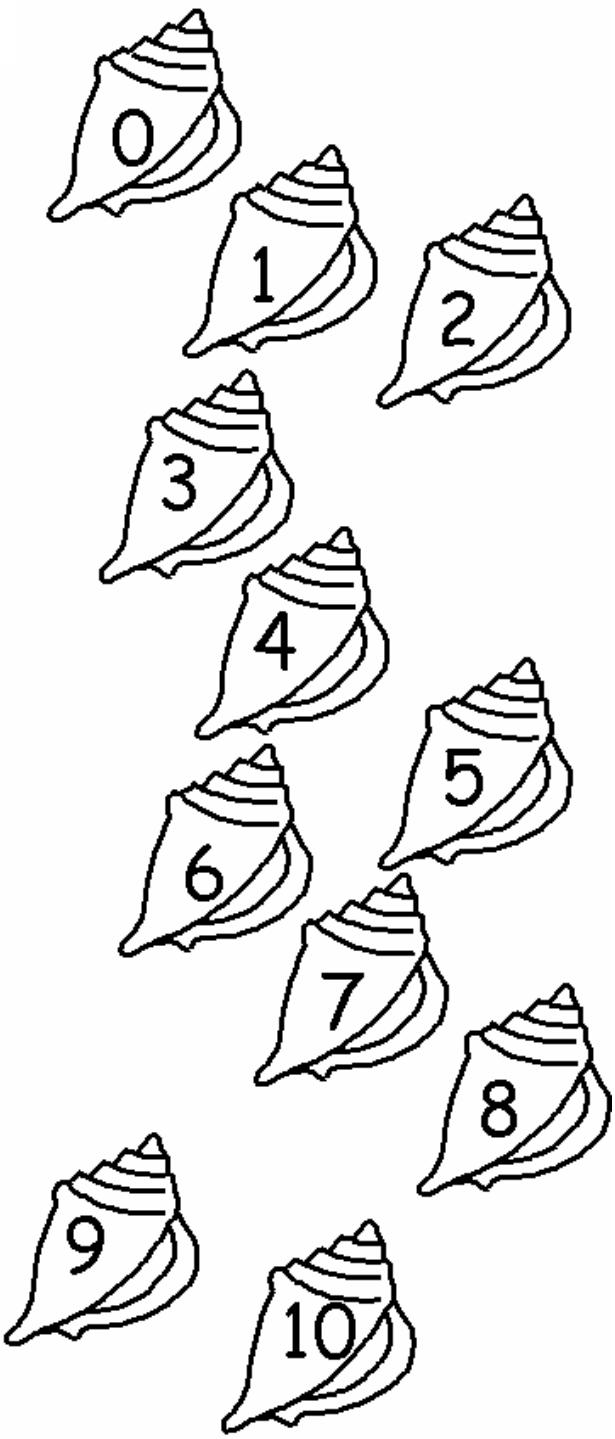

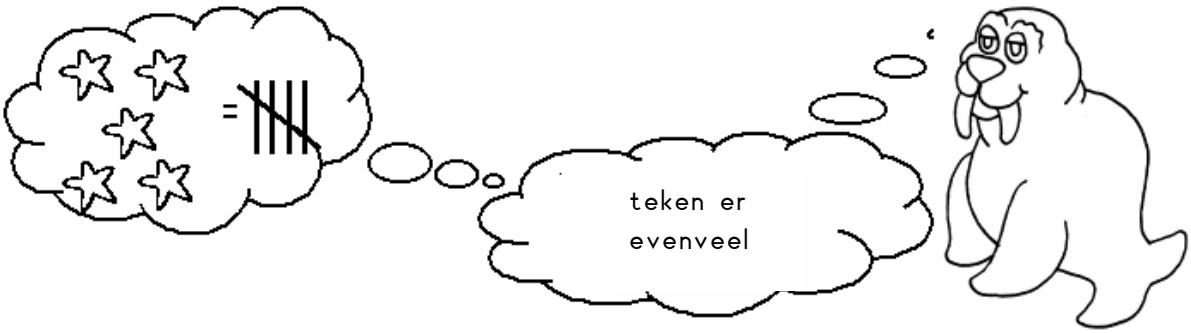

wie kan er doortellen?

0	1	
8	9	
2	3	
6	7	
4	5	

=

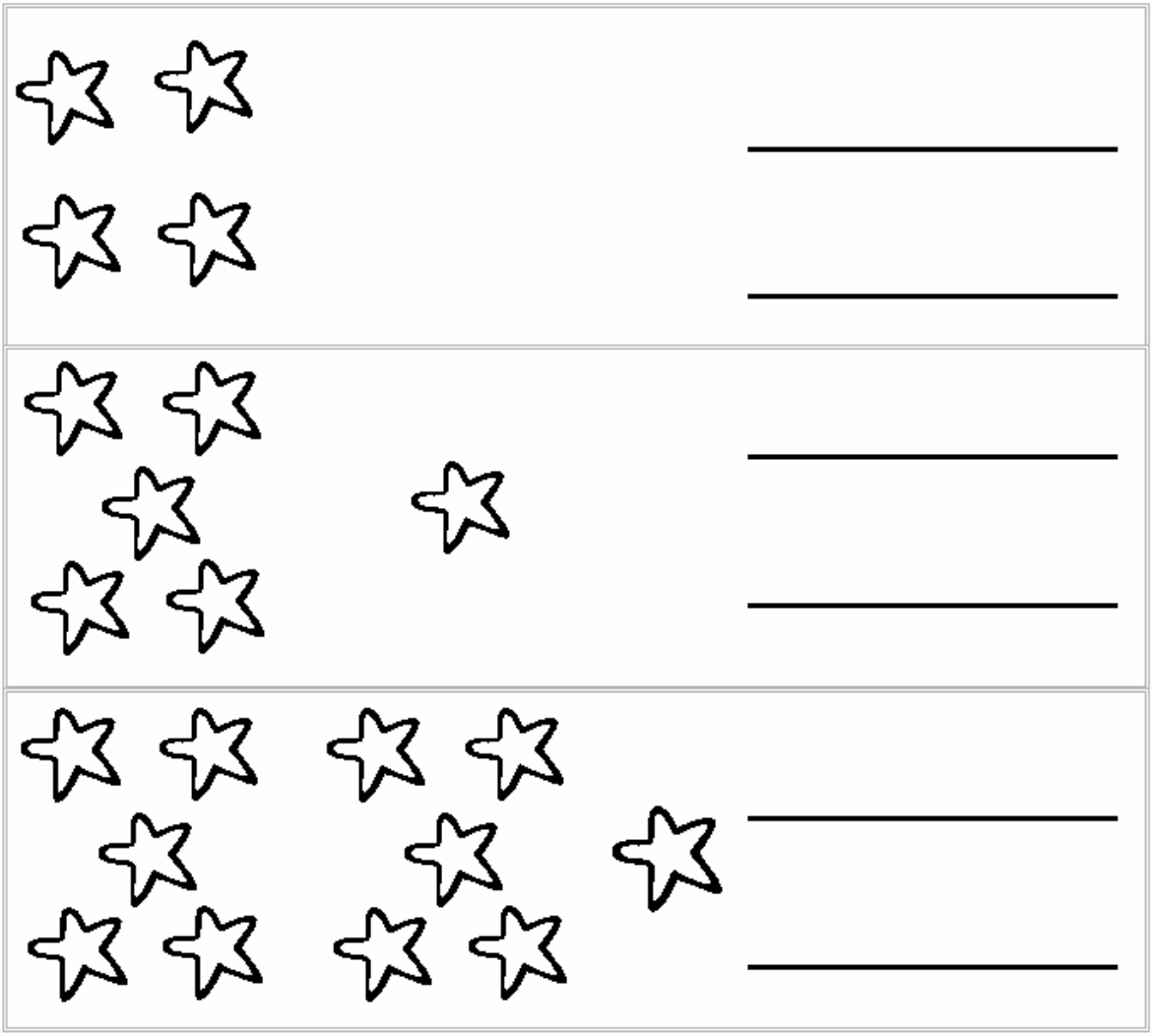

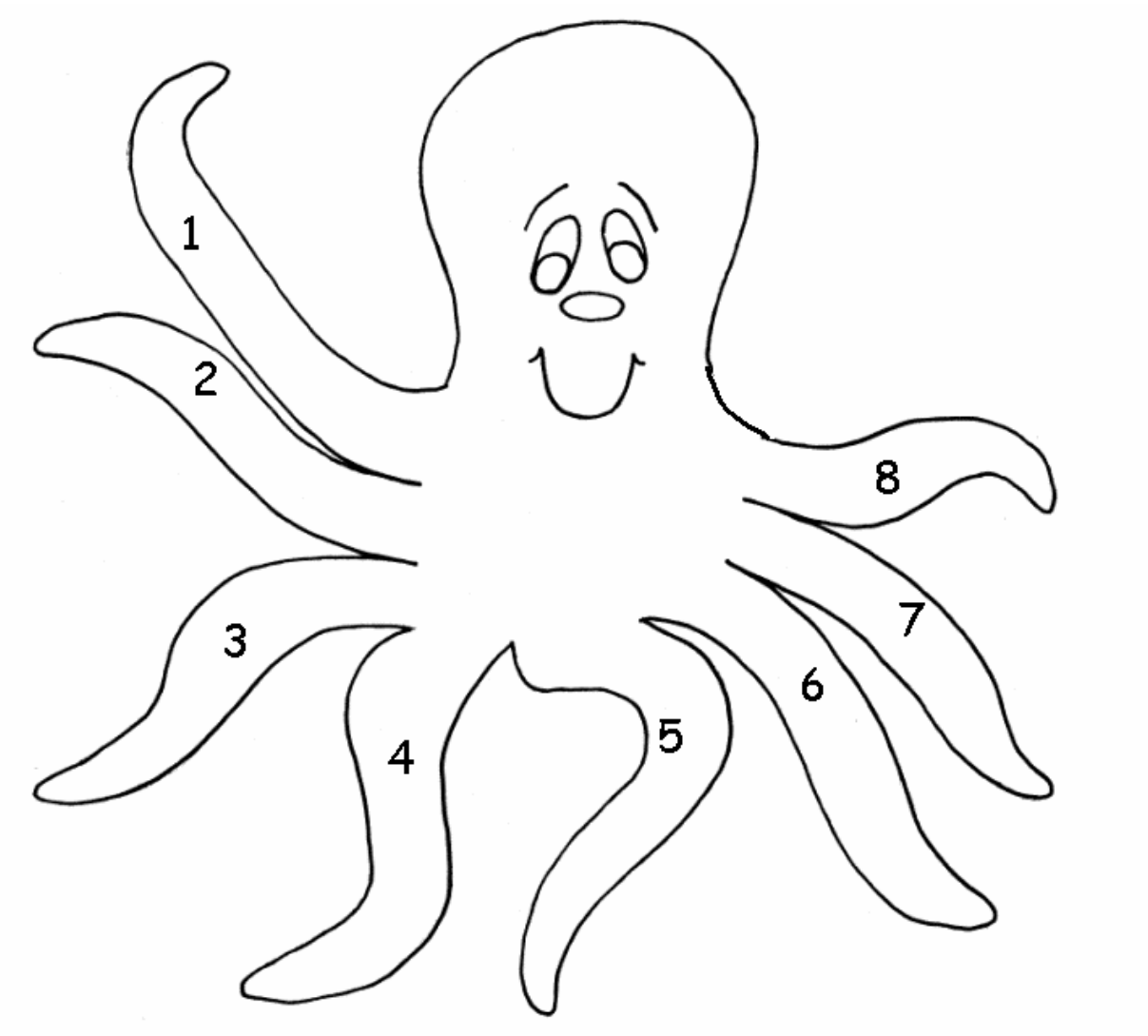

teken er
evenveel

1
2
3
4
5
6
7
8

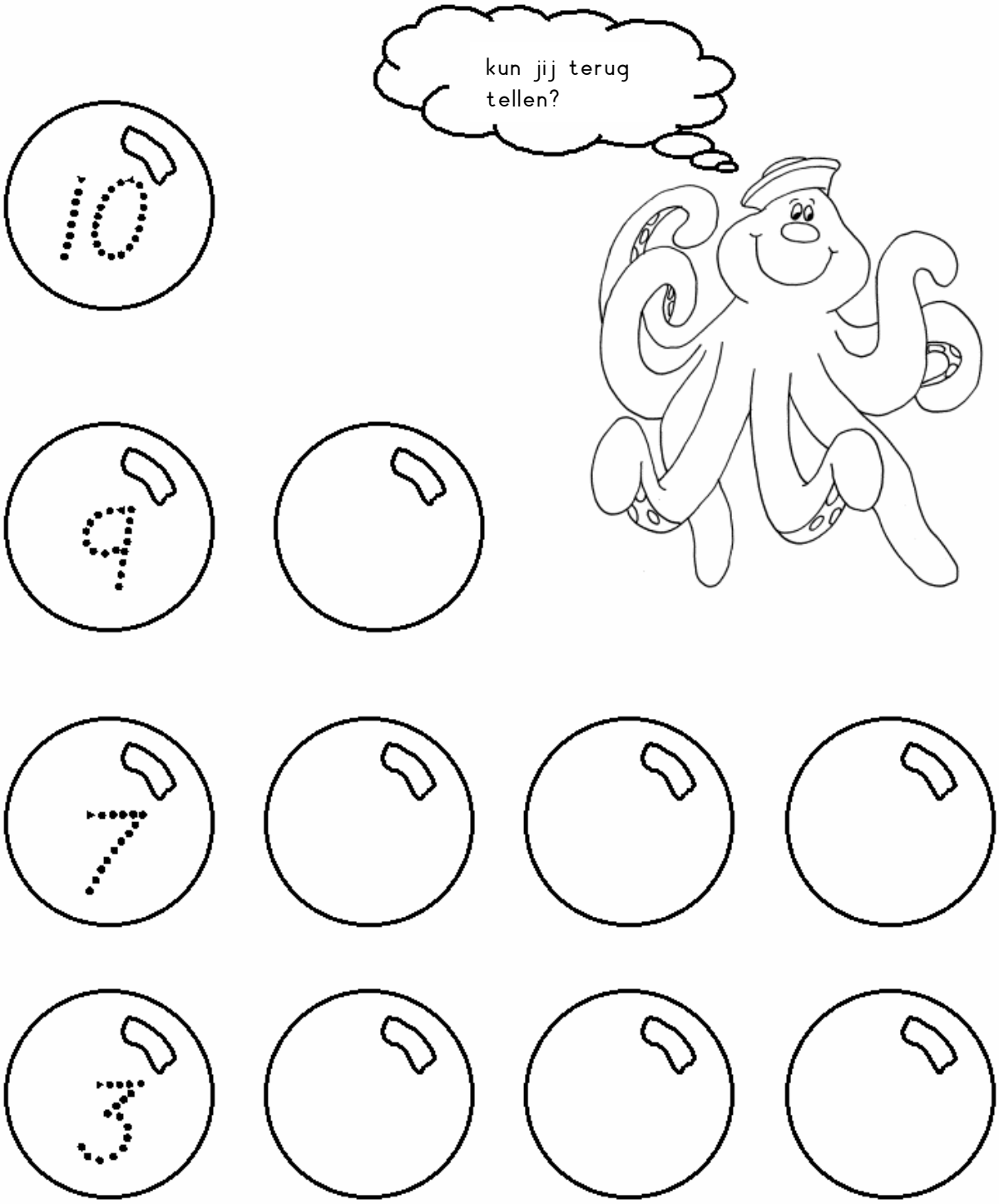
kun jij terug tellen?
10
9
7
3