Vraag: Tellen 0 tot en met 5

	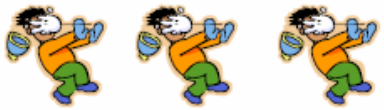	2
	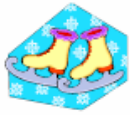	0
	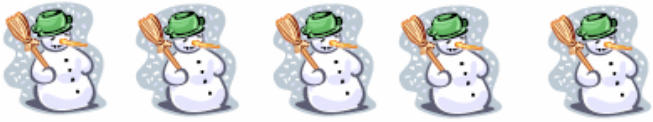	5
		1
	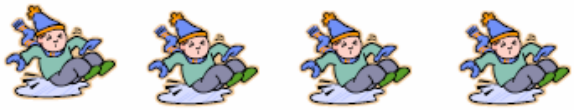	3
	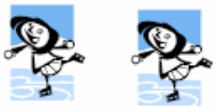	4

Antwoorden:

	2 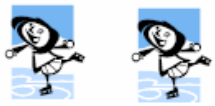
	0
	5 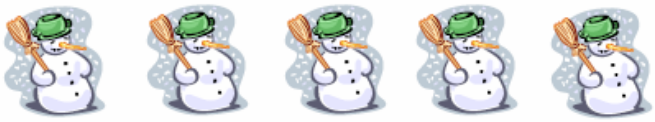
	1 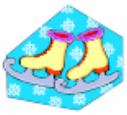
	3 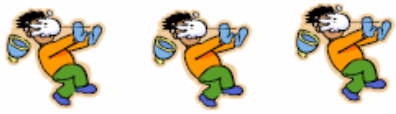
	4 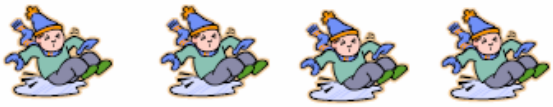